Growing Garden

Measurement Game

1

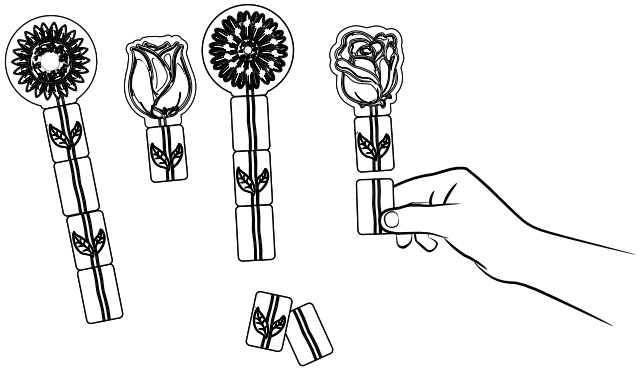

Use all the cards to build four flowers with stems.

2

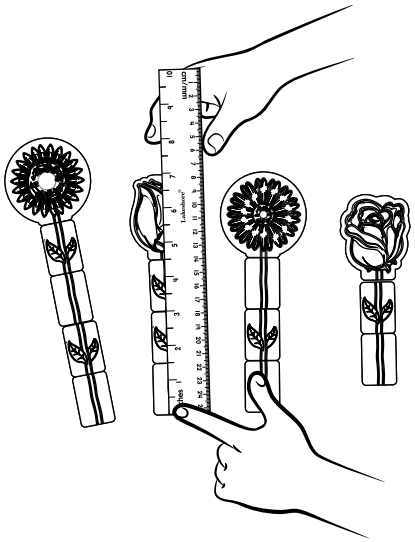

Use the ruler to measure each flower in inches.

3 Write each flower's height in inches on the card.

flower	inches	cm
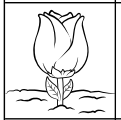		
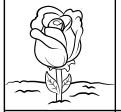		
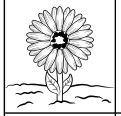		
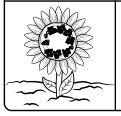		

4

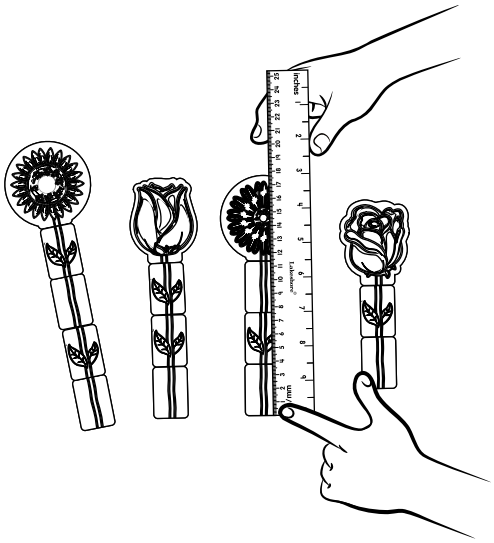

Try measuring in centimeters.

© Lakeshore

flower	inches	cm
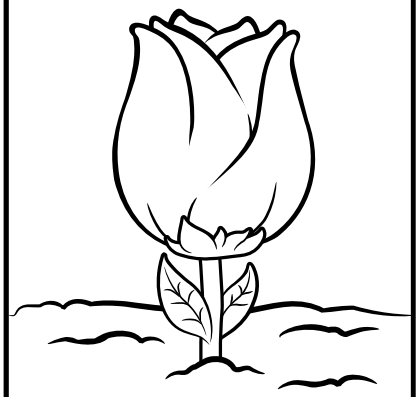		
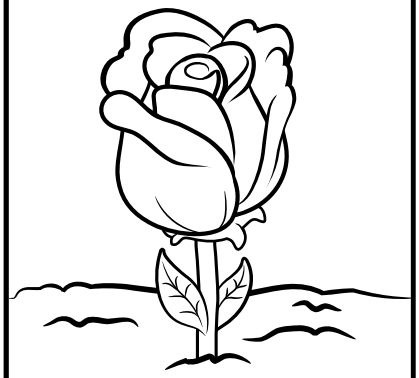		
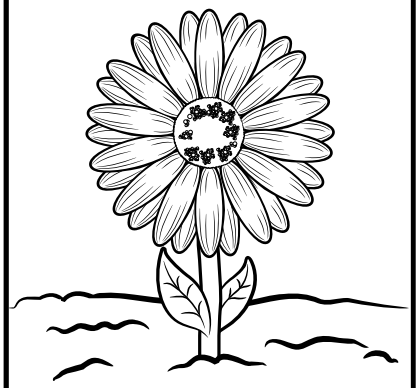		
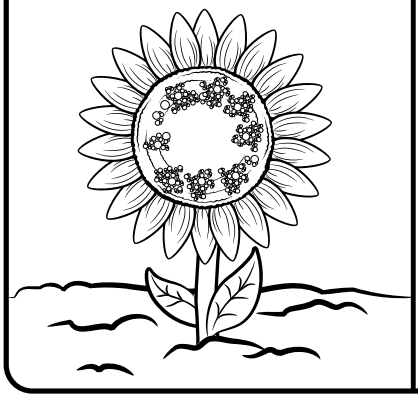		

© Lakeshore

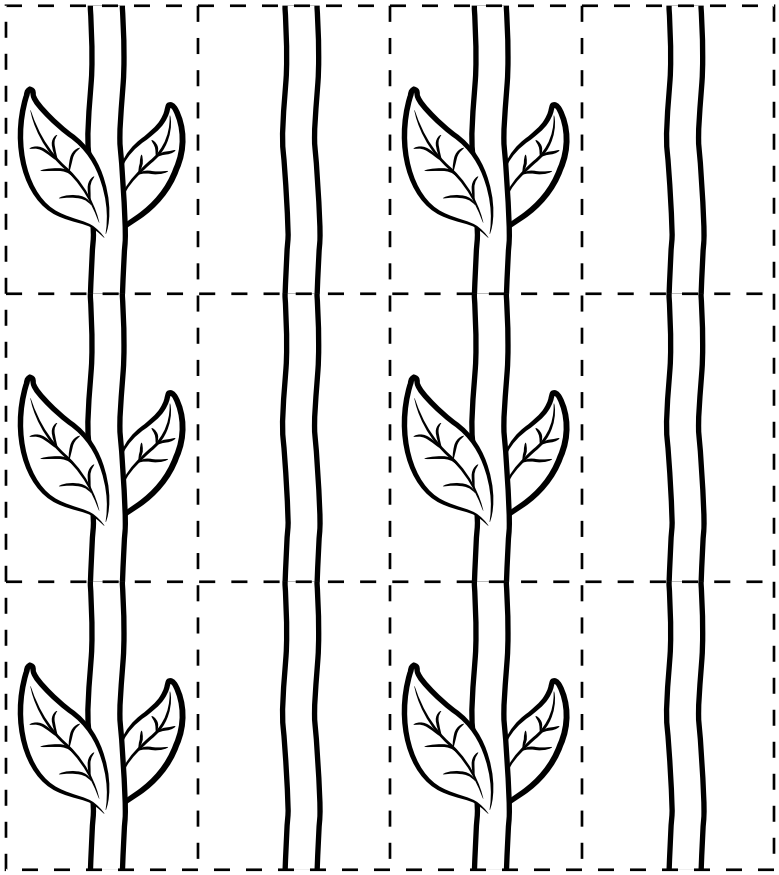

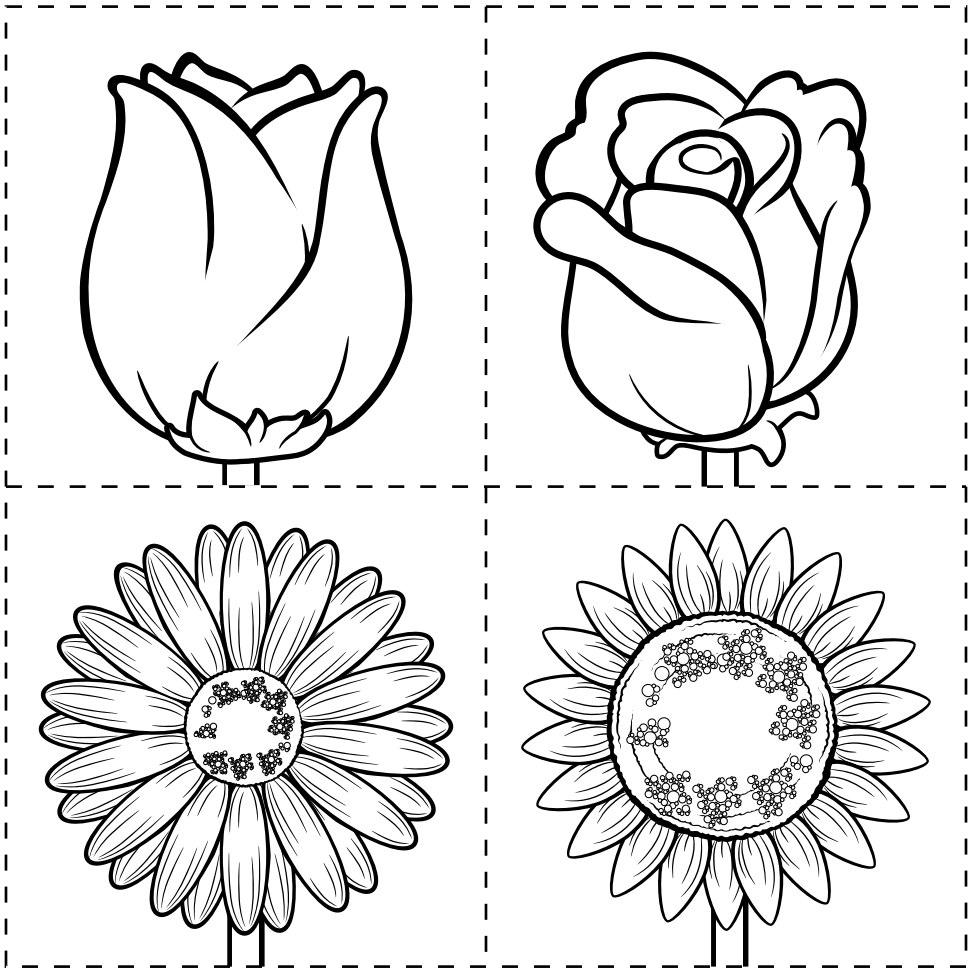

© Lakeshore

Note: Print at full size to ensure accurate measurements.

©Lakeshore

Note: Print at full size to ensure accurate measurements.